Summary 3.06

Circles are round, have no straight sides, and no vertices. **Triangles** have 3 straight sides and 3 vertices.

Circles

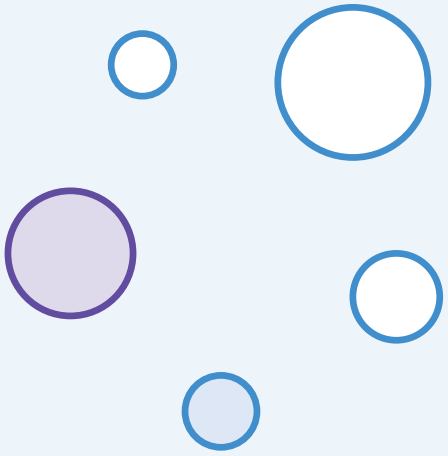

Triangles

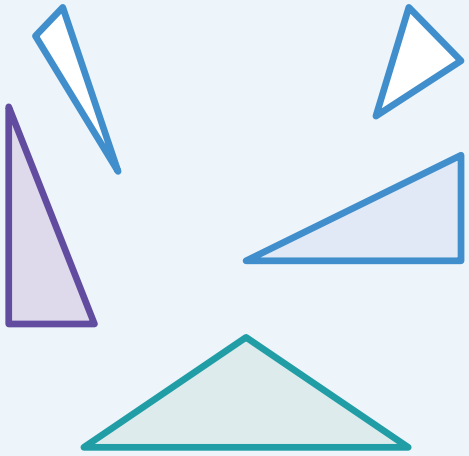

Practice 3.06

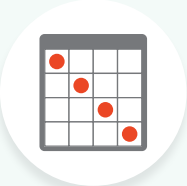

Choose from these Centers.

Bingo

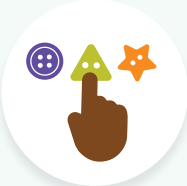

Images and Numbers

Counting Collections

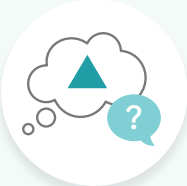

Sort and Count

Mystery Shape

Grade K Shapes

Practice 3.06

Name _____

1

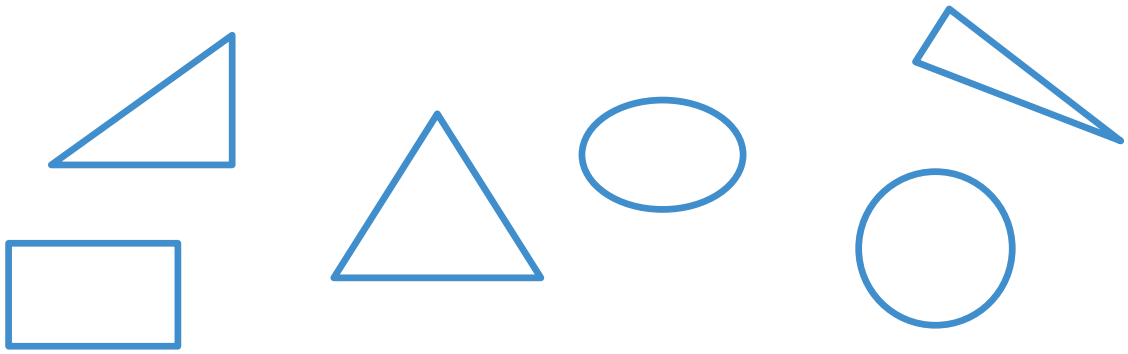

2

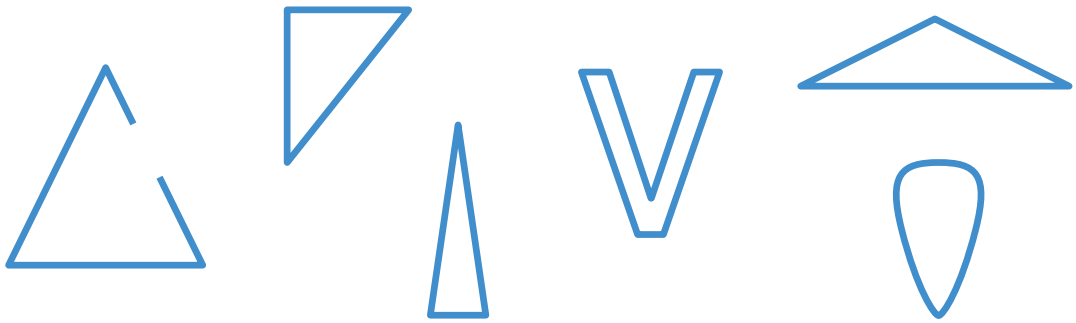

3

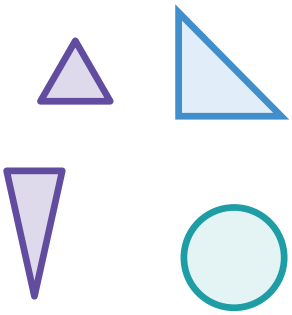

△ triangles

4

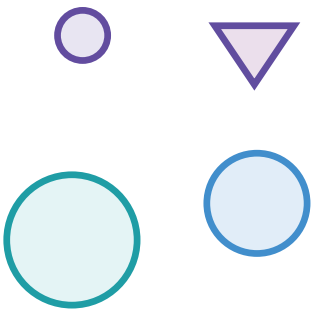

○ circles

Directions:

1–2. Color **3** triangles. Cross out the shapes that are not triangles.

3–4. Cross out the shape that does not belong.

Practice 3.06

Name _____

Spiral Review

5

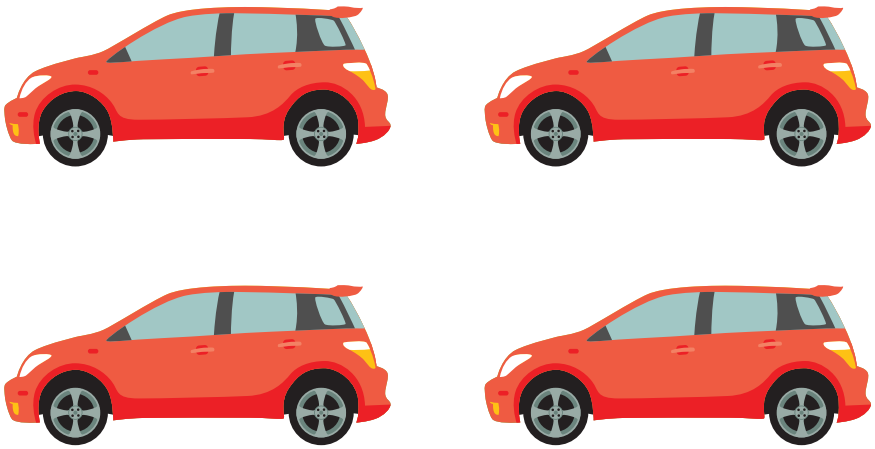

_____

6

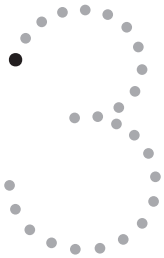

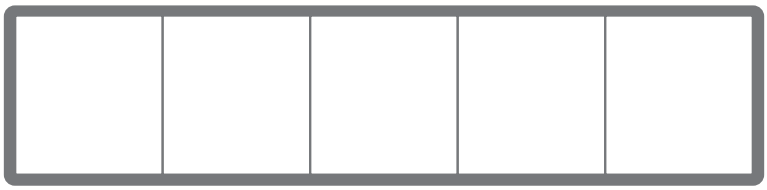

Directions:

5. Cross out the circles in each picture. Count the circles and write the number that tells how many.

6. Trace the number and then fill in the 5-frame to show 3.